End Behavior, Domain, and Range Name: _____ A#____

For each of the following functions identify the key features of the graph.

1.

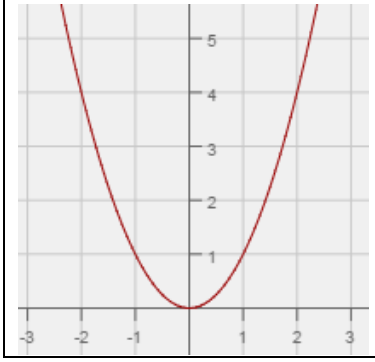

Function Family:	
Equation of Parent Function:	
Domain:	Range:
End Behavior:	

2.

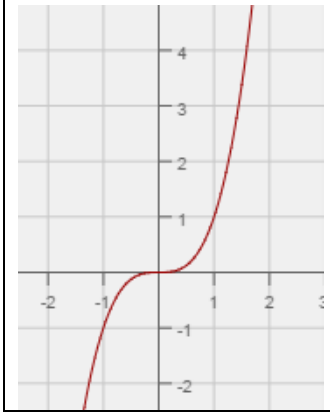

Function Family:	
Equation of Parent Function:	
Domain:	Range:
End Behavior:	

3.

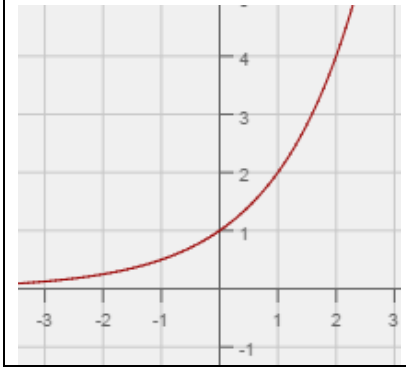

Function Family:	
Equation of Parent Function:	
Domain:	Range:
Asymptote:	
End Behavior:	

4.

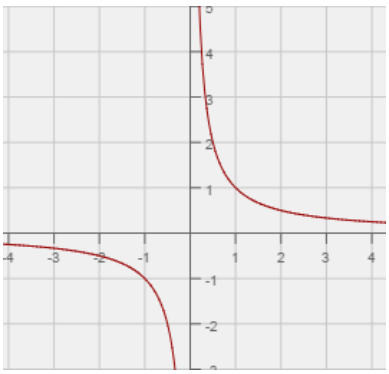

Function Family:	
Equation of Parent Function:	
Domain:	Range:
Horizontal Asymptote:	Vertical Asymptote:
End Behavior:	

5.

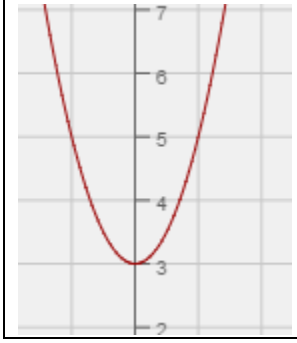

Function Family:	
Equation of Parent Function:	
Transformation:	
Domain:	Range:
End Behavior:	

6.

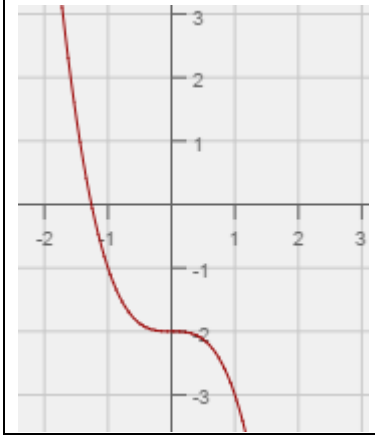

Function Family:	
Equation of Parent Function:	
Transformation:	
Domain:	Range:
End Behavior:	

7.

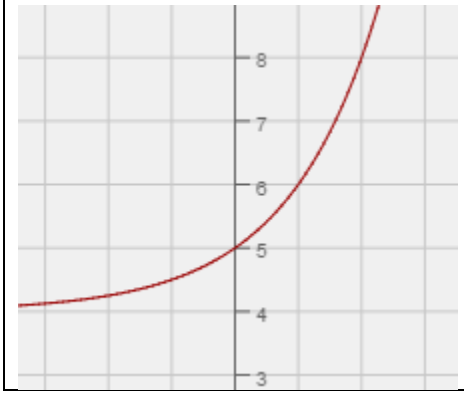

Function Family:	
Equation of Parent Function:	
Transformation:	
Domain:	Range:
Asymptote:	
End Behavior:	

8.

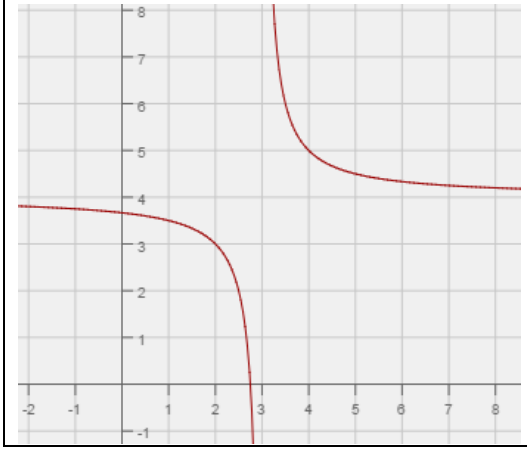

Function Family:	
Equation of Parent Function:	
Transformation:	
Domain:	Range:
Horizontal Asymptote:	Vertical Asymptote:
End Behavior:	